Set A: Test 1

There are **8 questions** in this test. Give yourself **10 minutes** to answer them all.

1.

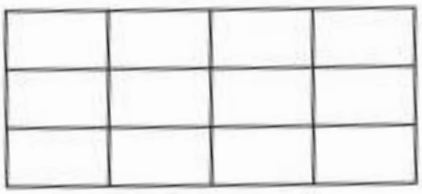

Shade $\frac{1}{3}$ of this shape.

1 mark

2. Mr Hamilton sells his sports car for £32 523.

Round this number to:

The nearest £100

£

The nearest £1000

£

1 mark

3.

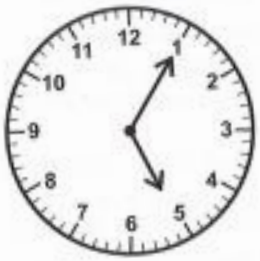

The clock below shows the time that Craig needs to wake up in the morning to start his paper round.

Circle the time he needs to set the alarm on his digital clock for.

01:05 05:01 05:05 05:10

1 mark

© CGP

4.

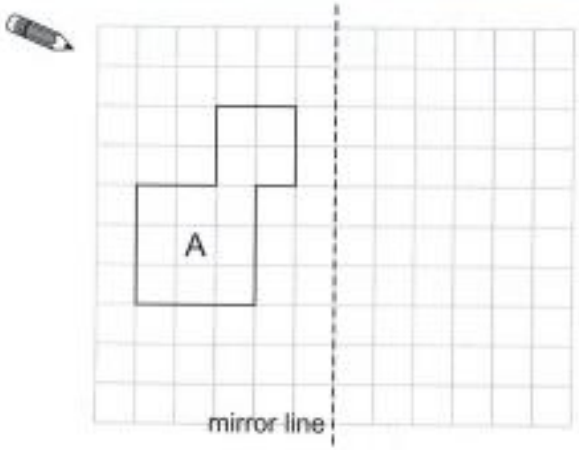

Reflect shape A in the mirror line. Label the reflected shape B.

1 mark

5.

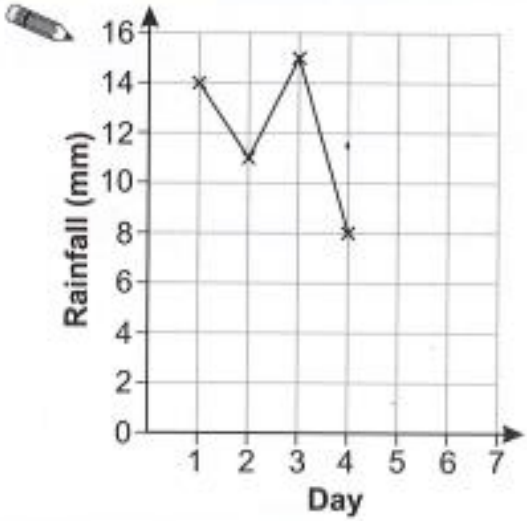

Aisha recorded how much rain fell in her garden each day for 7 days. She recorded the daily totals in the table below.

Use the information in the table to complete the line graph.

Day	Rainfall (mm)
1	14
2	11
3	15
4	8
5	6
6	13
7	9

1 mark

Which day had the smallest amount of rainfall?

1 mark

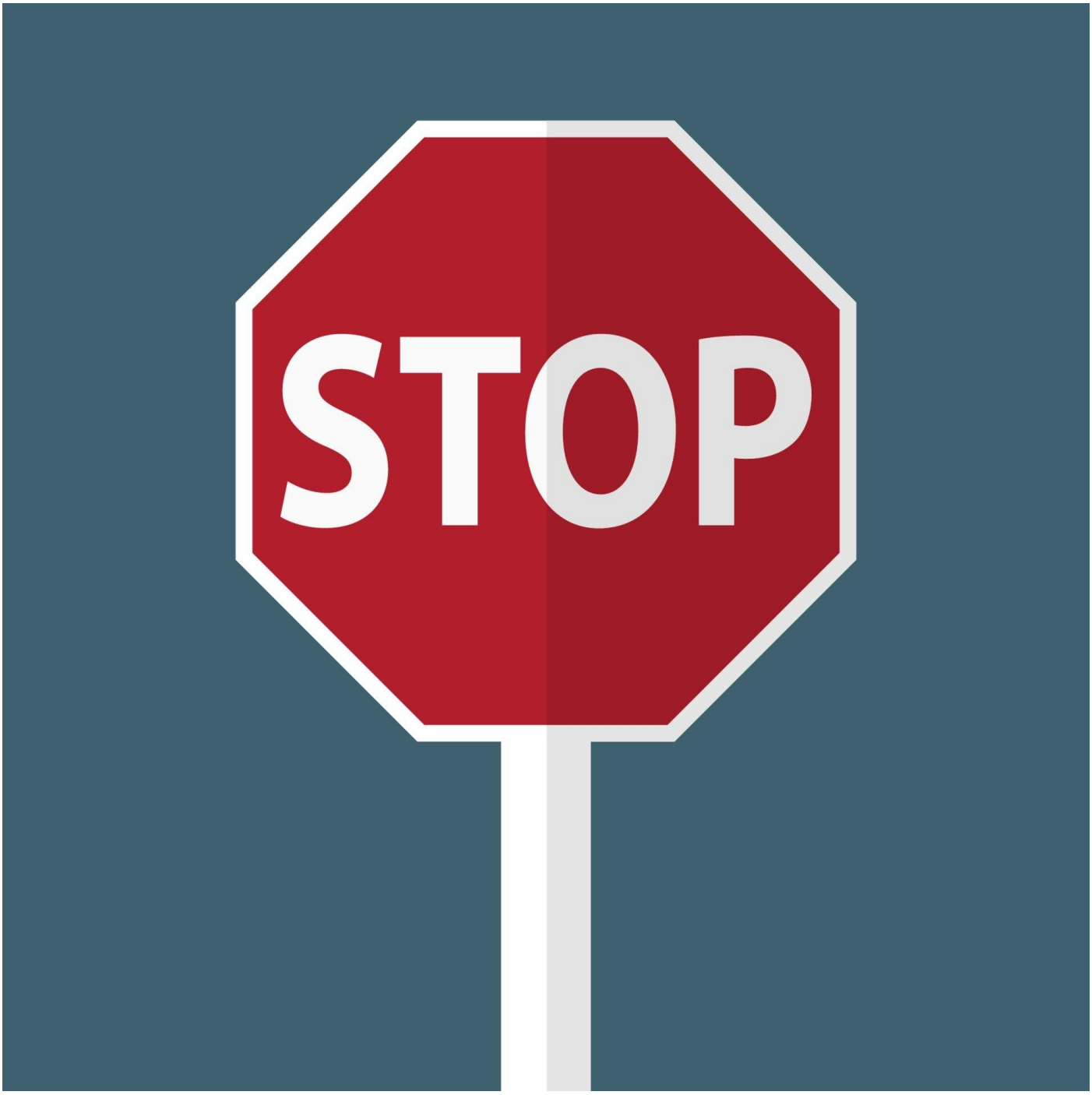

Only Scroll down if you have finished your homework.

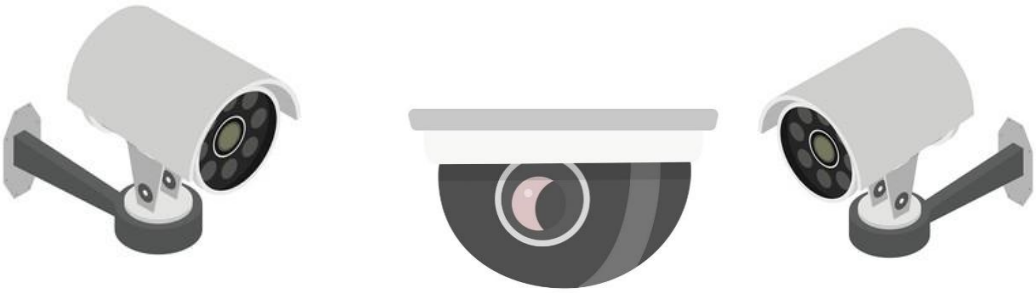

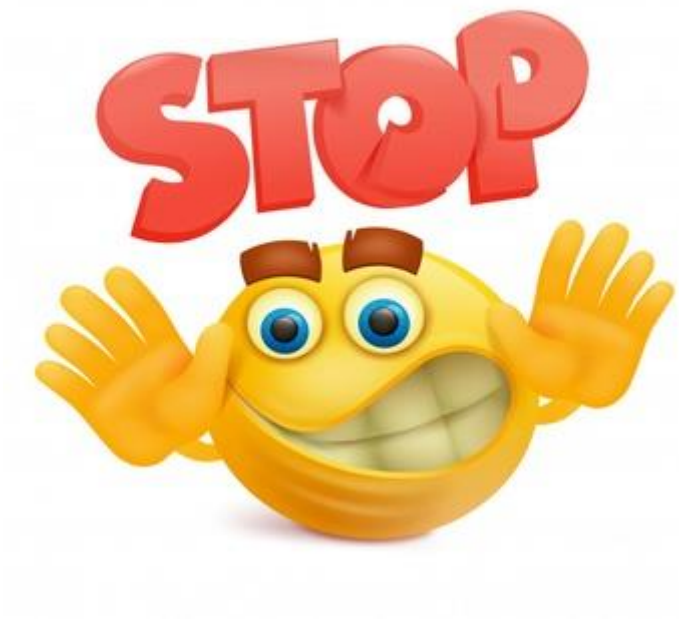

Answers to be revealed on the next page!

Test 1 — pages 2-4

1.

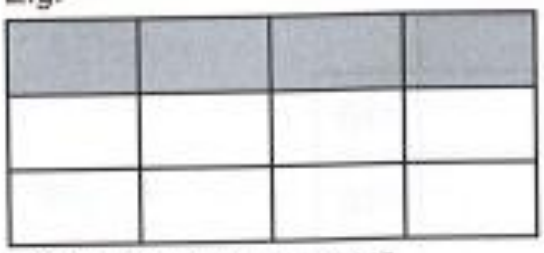

1 mark for any four rectangles shaded

   E.g.

   Topic tested: FRACTIONS

2. **1 mark for both correct**

   £32 500
   £33 000
   Topic tested: ROUNDING

3. **1 mark**

   05:05
   Topic tested: TIME

4.

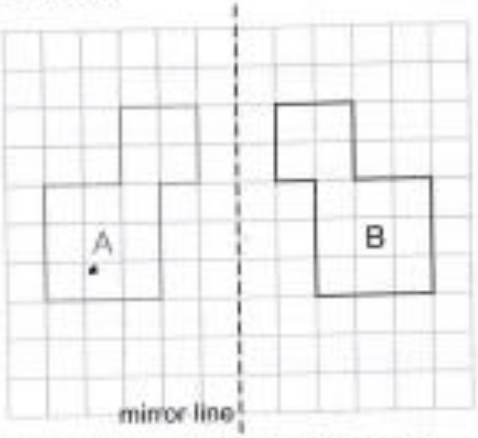

1 mark

   Topic tested: REFLECTION

5.

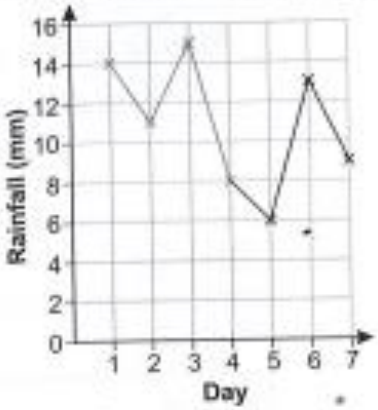

1 mark for all three points plotted correctly and joined with straight lines

   1 mark
   Day 5
   Topic tested: LINE GRAPHS